Converting Time Between Digital and Analogue Clocks

1. Convert the following times on these analogue clocks to digital time.

a)

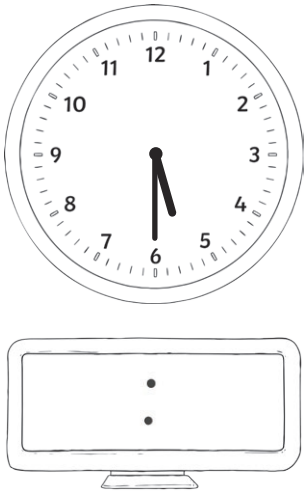

b)

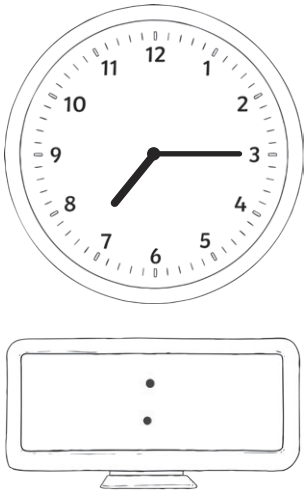

c)

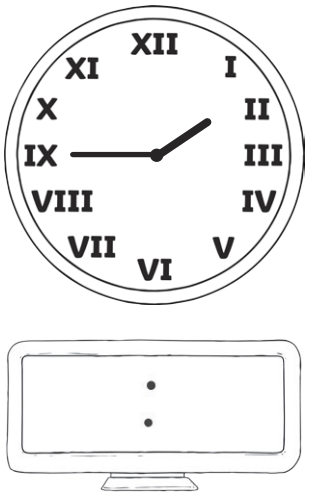

d)

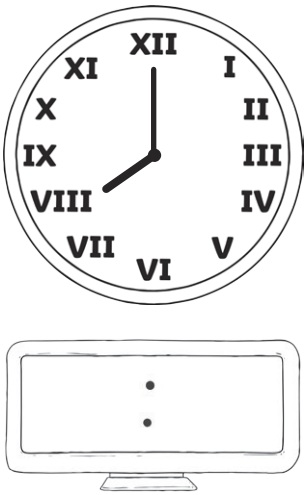

e)

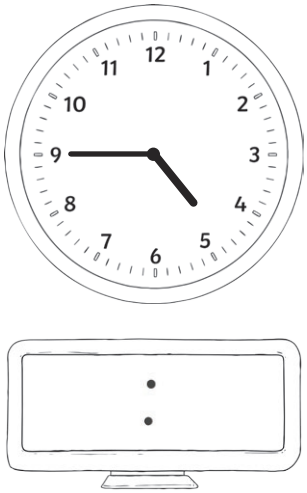

f)

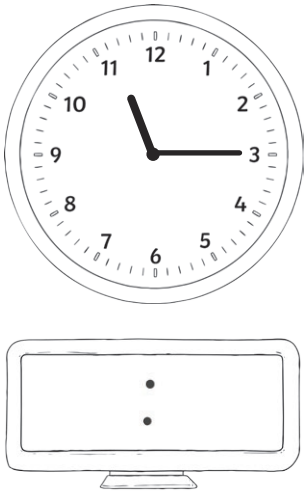

visit twinkl.com

2. Draw the following times on these clock faces.

a)

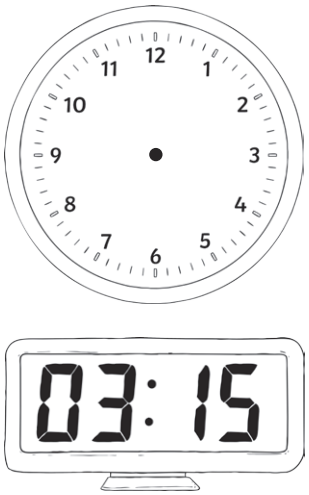

b)

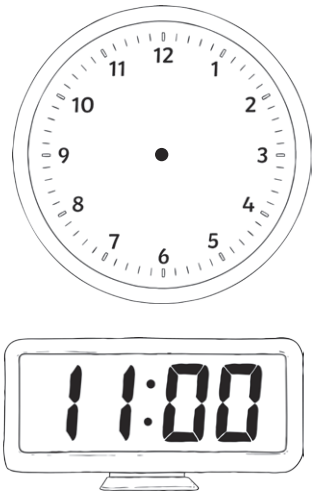

c)

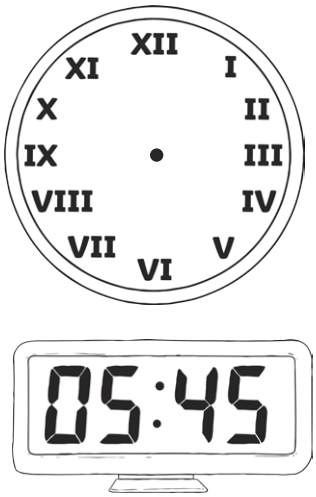

d)

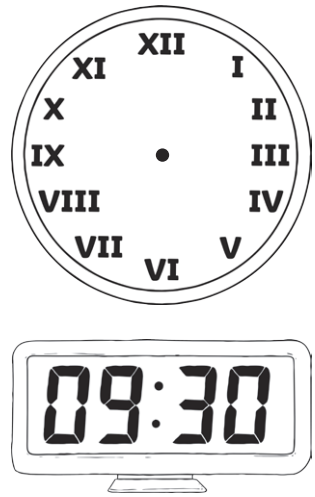

e)

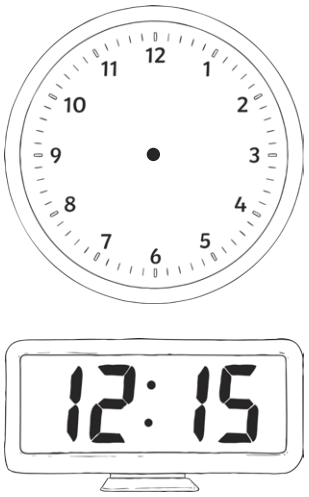

f)

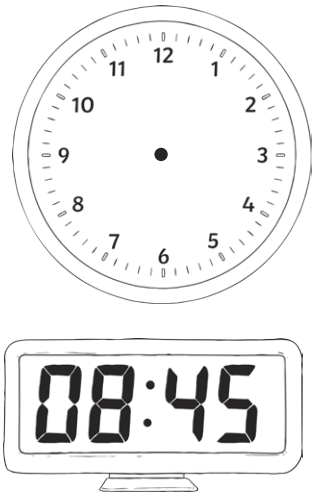

visit twinkl.com

Converting Time Between Digital and Analogue Clocks **Answers**

1.

a) **05:30** also accept **17:30**

b) **07:15** also accept **19:15**

c) **01:45** also accept **13:45**

d) **08:00** also accept **20:00**

e) **04:45** also accept **16:45**

f) **11:15** also accept **23:15**

2.

a)

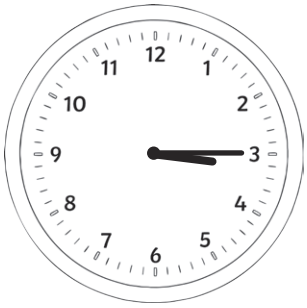

b)

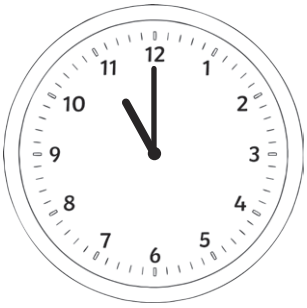

c)

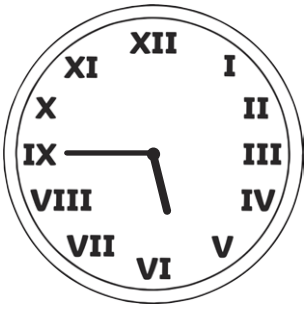

d)

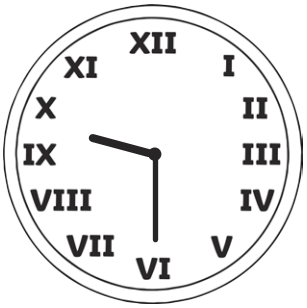

e)

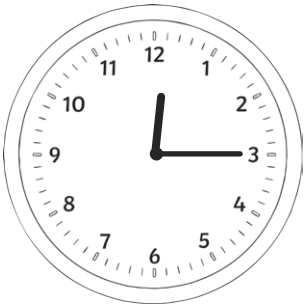

f)

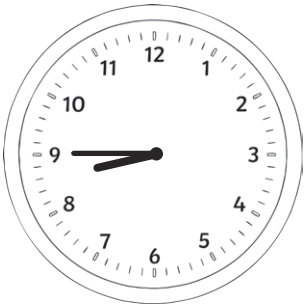